Doon Public School Bhuj

Holiday Homework Instructions

Important Guidelines :

Summer vacations are round the corner. Its time for relaxation ,enjoyment and staying connected to academics. This is your holiday homework for **Maths** which you have to complete in your creative Notebook.

1. This homework will be thoroughly checked on reopening of the School.
2. The holiday homework must be done in a very neat and presentable manner.
3. Write the answers in proper place.
4. Do your work on daily basis.
5. Follow instructions given in detail through out the worksheet.

Class: LKG

Subject-Maths

Demographic Test **Page-3**

Q.1 Write numbers from 1-20.

1		1	1						
2		1	2						
3		1	3						
4		1	4						
5		1	5						
6		1	6						
7		1	7						
8		1	8						
9		1	9						
1	0	2	0						

Q2. Write numbers from 1-20.

1		1	1						
2		1	2						
3		1	3						
4		1	4						
5		1	5						
6		1	6						
7		1	7						
8		1	8						
9		1	9						
1	0	2	0						

CH-1 Comparison **Page-4**

- **Big and Small**

Q-1 Tick the bigger fish.

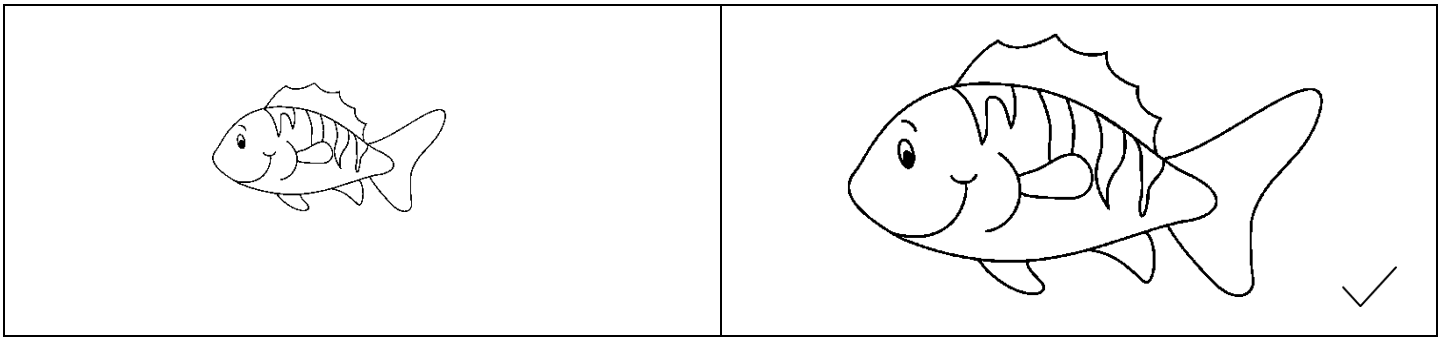

Q-2 Tick the smaller flower.

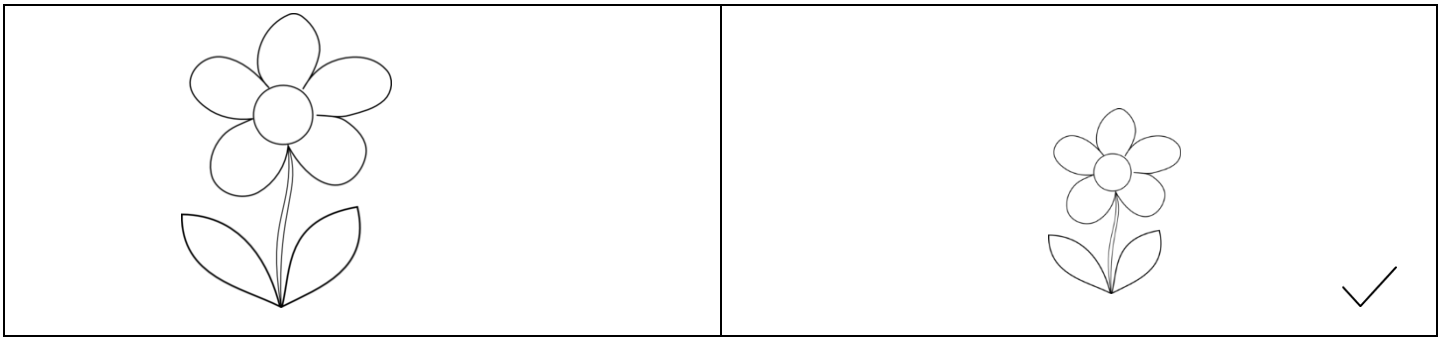

Q-3 Tick the bigger house.

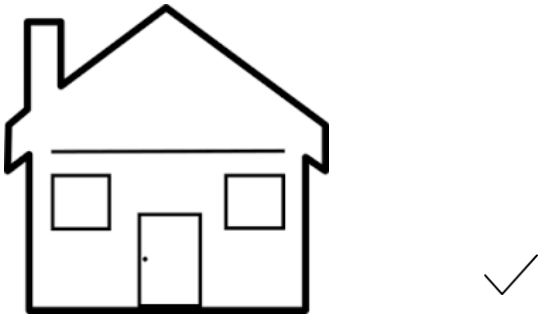

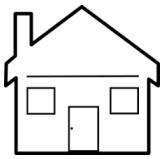

Q4.

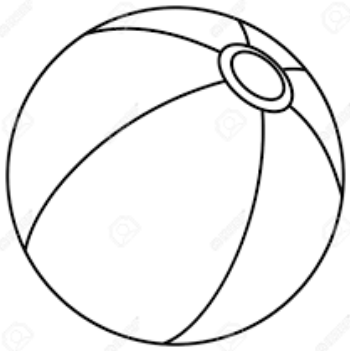

Draw a smaller ball in the box.

Draw a smaller ball here

Q5.

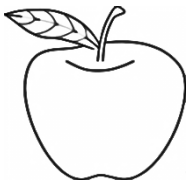

Draw a bigger apple in the box.

Draw a bigger apple here

Q6.

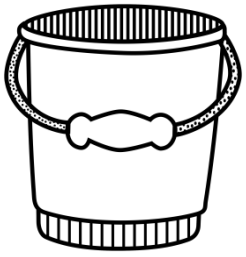

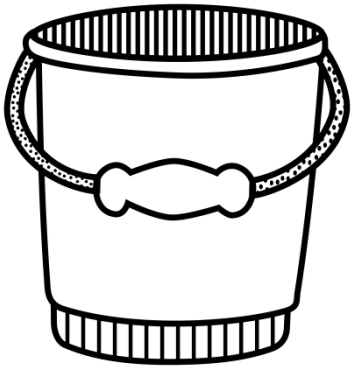

Color the bigger bucket green and the smaller bucket red.

Q7.

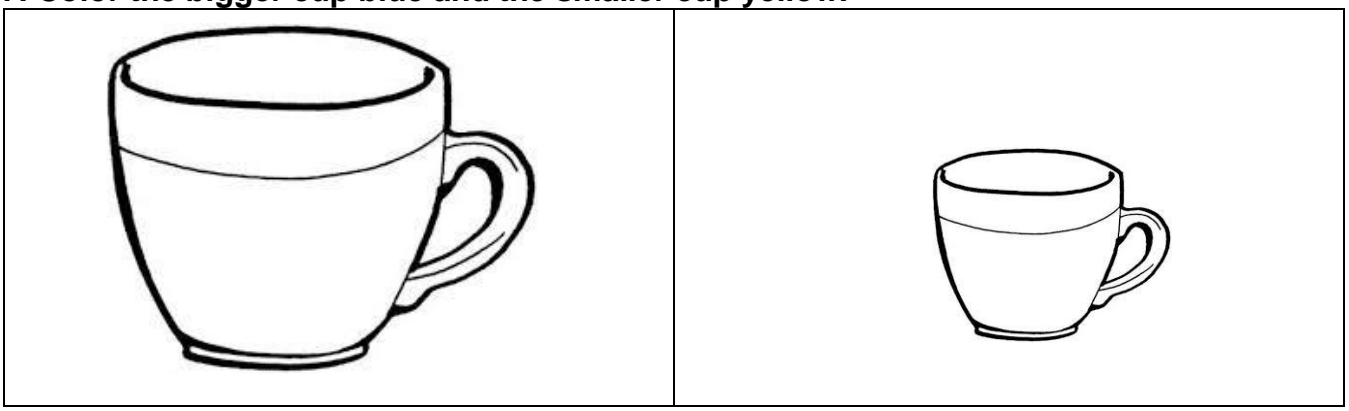

Color the bigger cup blue and the smaller cup yellow.

- **Long and Short** **Page-6**

Q1. Tick the Longer object and cross out the Shorter one.

1)

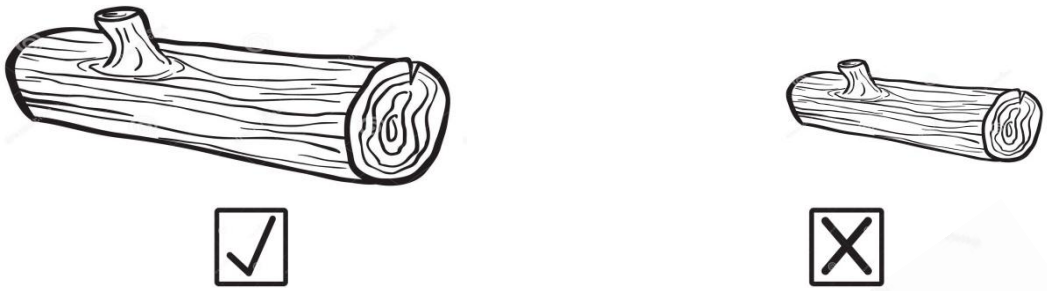

2)

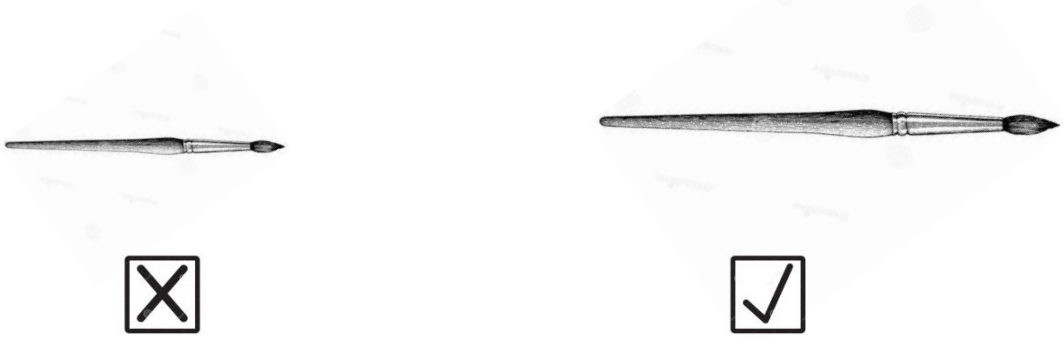

3)

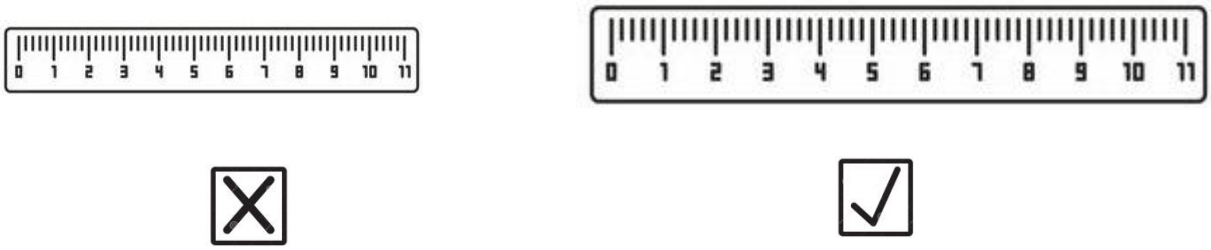

4)

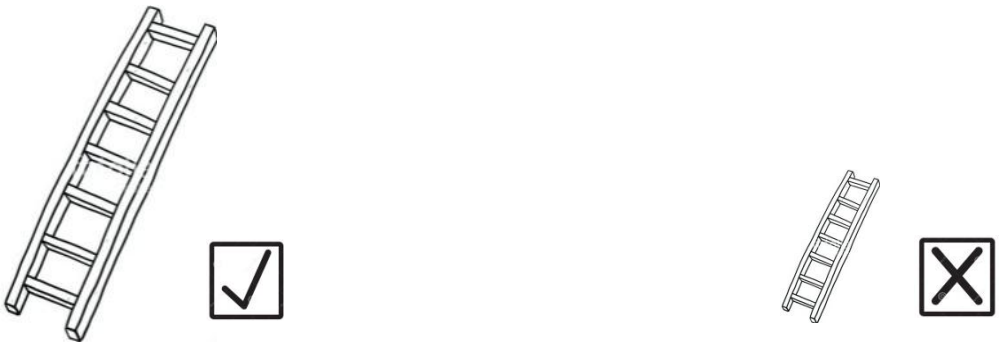

- **Tall and Short**

Q1.

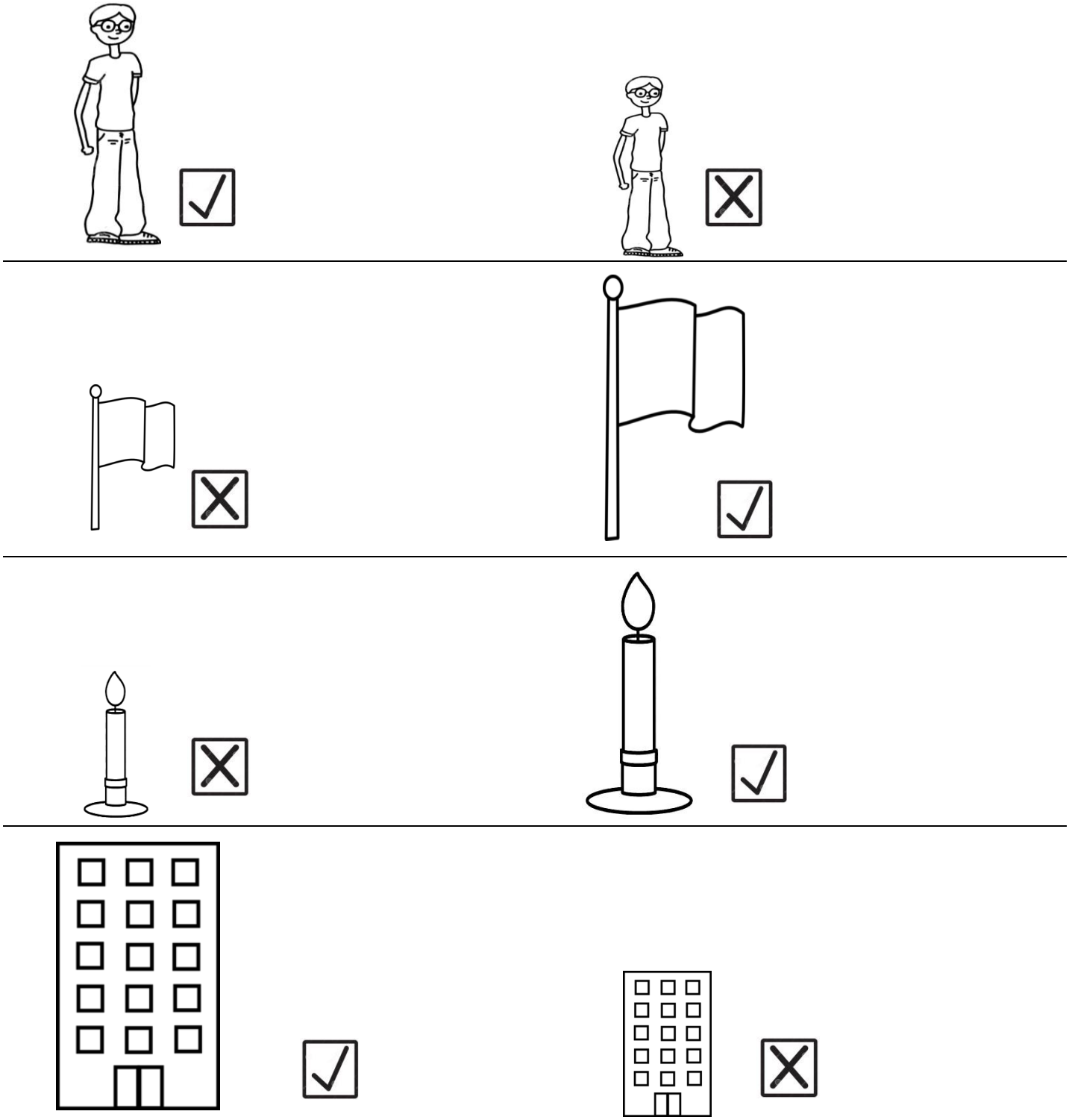

Tick the tall and cross out the short one.

- **Fat and Thin**
- **Q1. Tick the fat and cross out the thin.**

1)

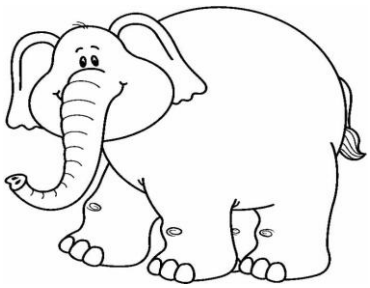

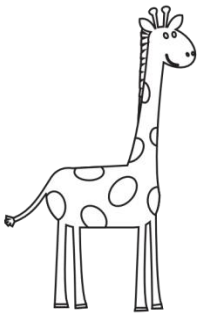

2)

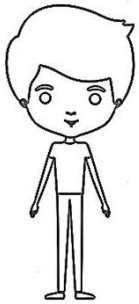

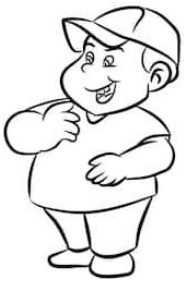

3)

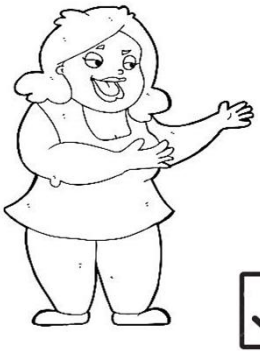

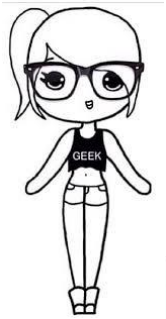

4)

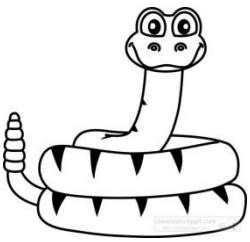

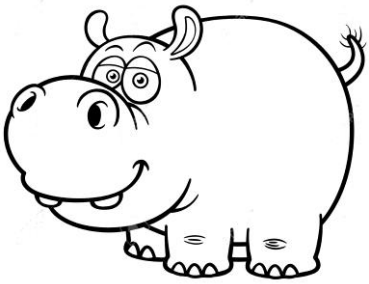

1 9 6 3

10 19

14

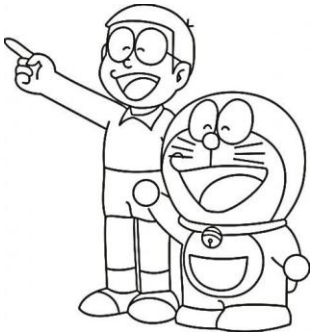

1	11	21	31	41	51	61	71	81	91
2	12	22	32	42	52	62	72	82	92
3	13	23	33	43	53	63	73	83	93
4	14	24	34	44	54	64	74	84	94
5	15	25	35	45	55	65	75	85	95
6	16	26	36	46	56	66	76	86	96
7	17	27	37	47	57	67	77	87	97
8	18	28	38	48	58	68	78	88	98
9	19	29	39	49	59	69	79	89	99
10	20	30	40	50	60	70	80	90	100

Q.1 : Write the numbers from 21- 30.

2	1						
2	2						
2	3						
2	4						
2	5						
2	6						
2	7						
2	8						
2	9						
3	0						

Q.2 : Write the numbers from 21- 30.

2	1						
2	2						
2	3						
2	4						
2	5						
2	6						
2	7						
2	8						
2	9						
3	0						

Q.1

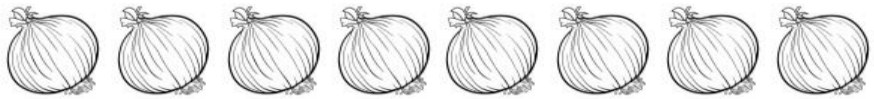

Count and circle the correct number.

11 (8) **9**

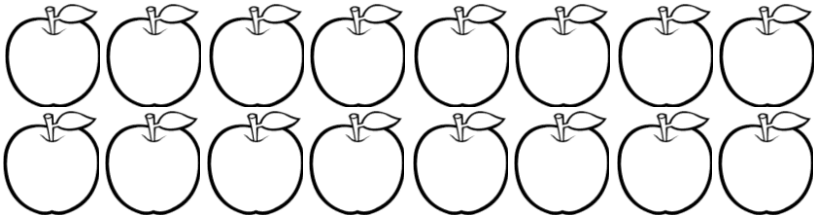

15 **13** (16)

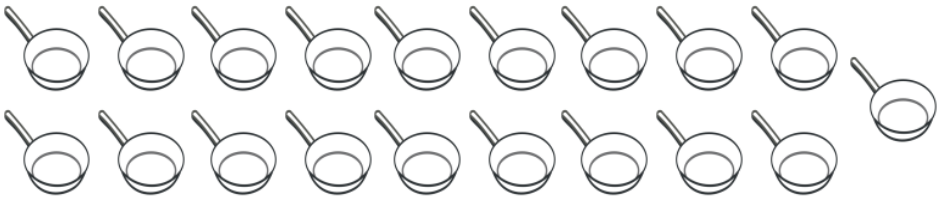

20 (19) **10**

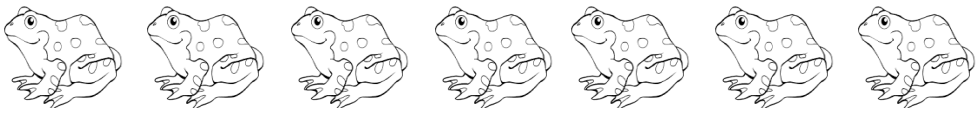

(7) **8** **6**

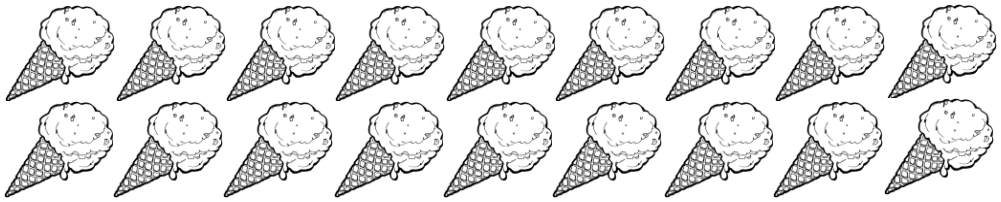

(18) **13** **14**

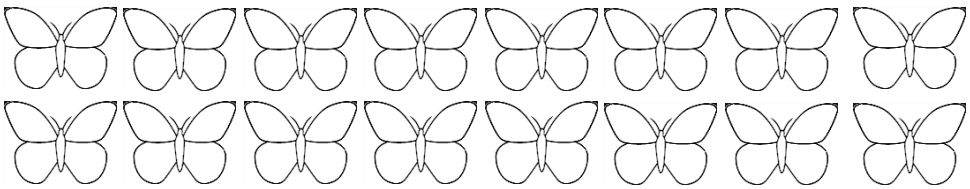

21 (16) **19**

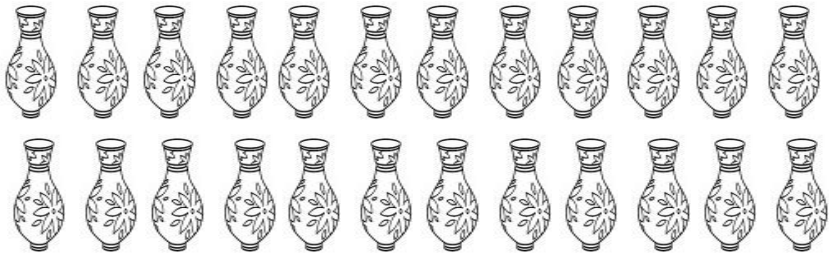

28 **22** (24)

Q.1 Count and circle the correct number.

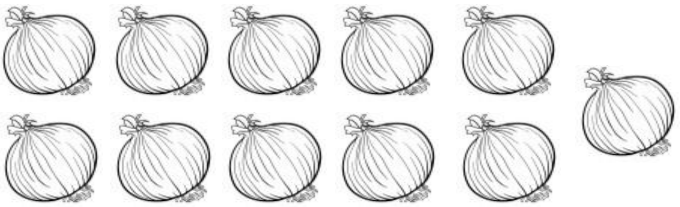

11 8 9

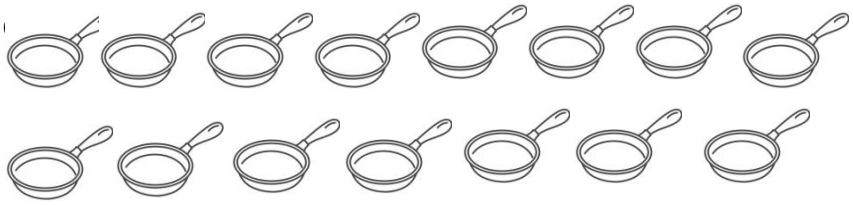

15 20 16

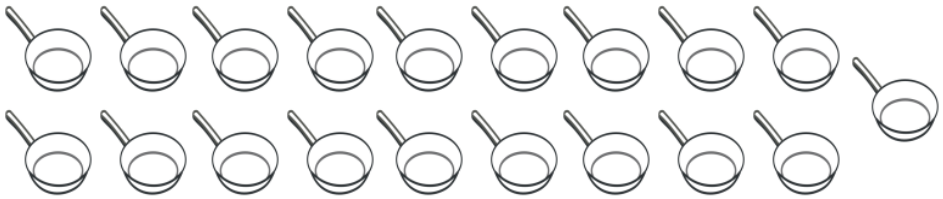

20 19 10

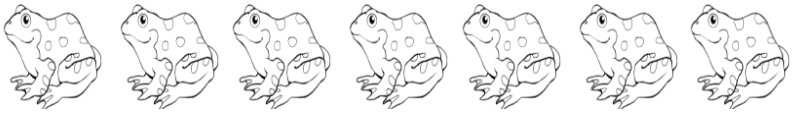

9 8 7

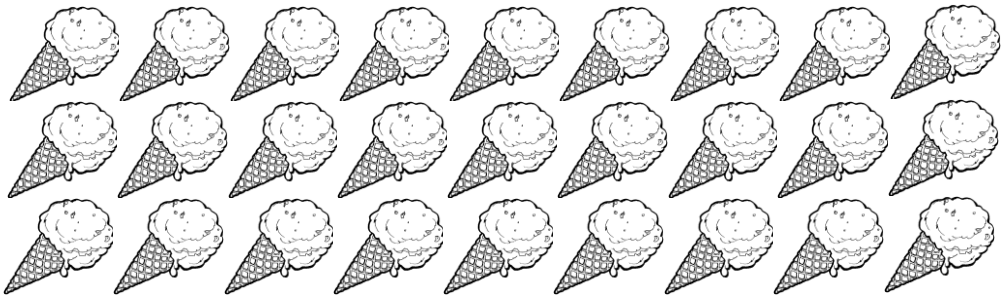

27 26 22

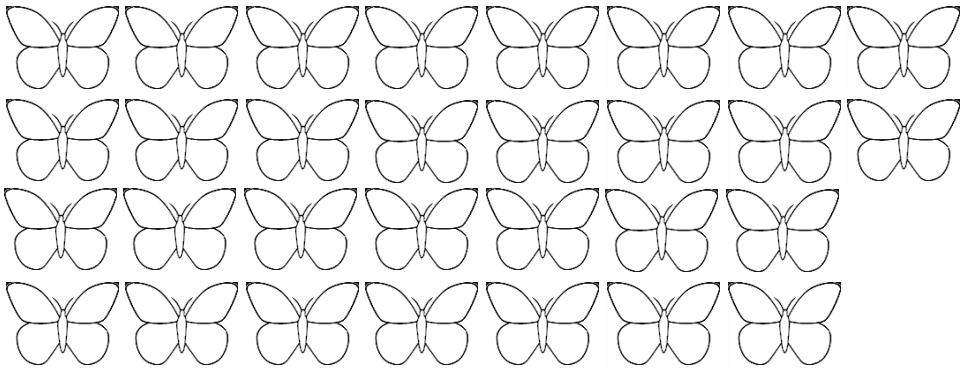

30 26 29

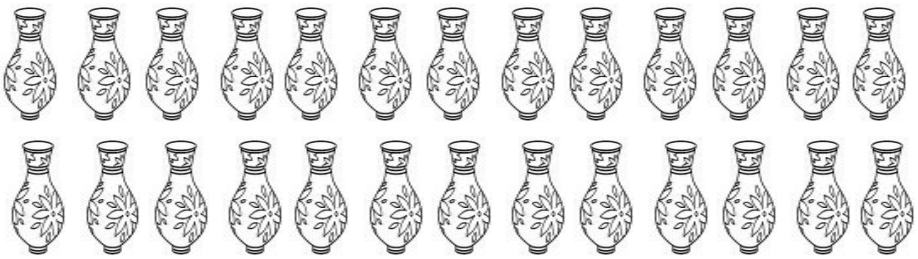

28 22 26

Q.1 Count and Write.

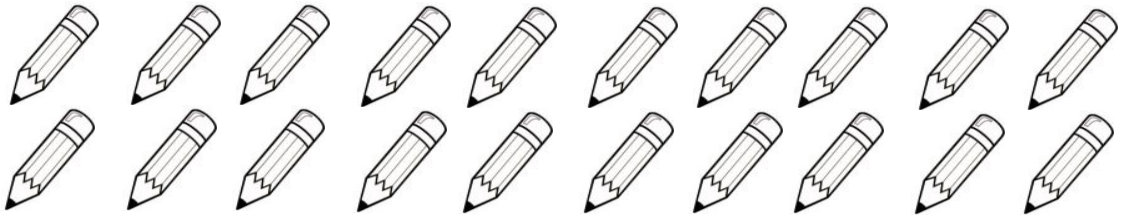

20

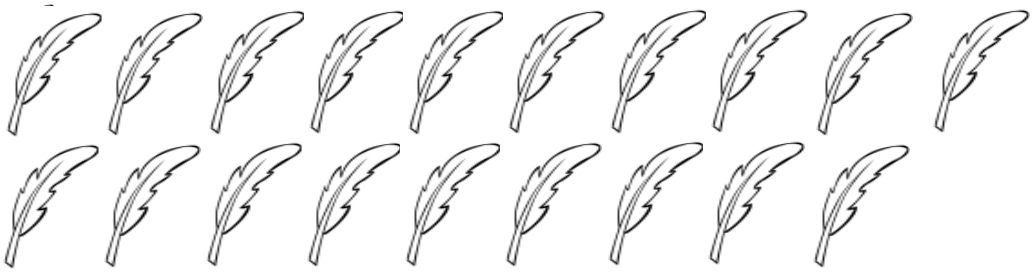

19

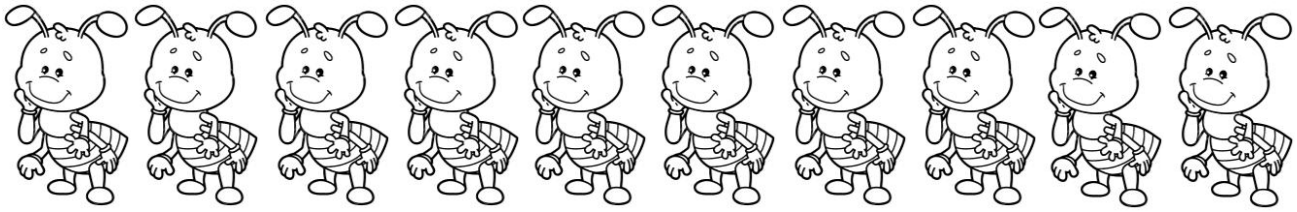

10

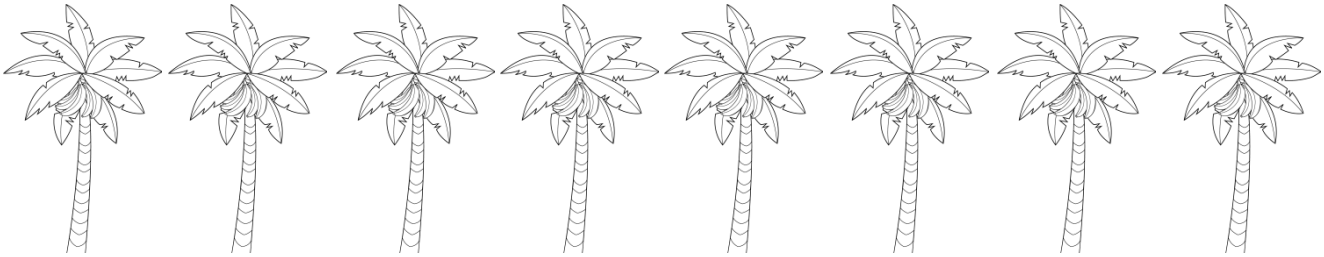

8

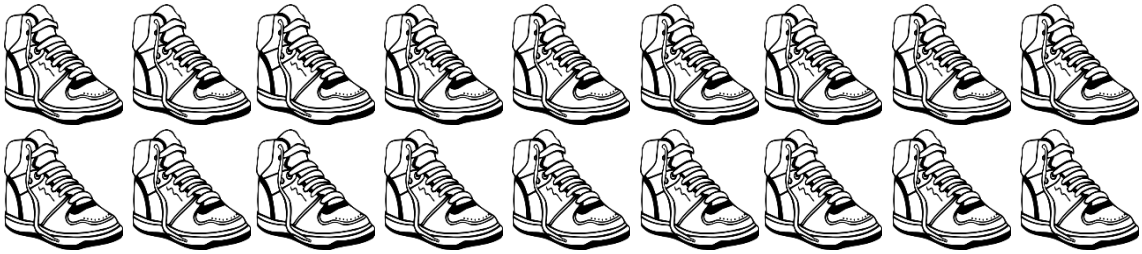

18

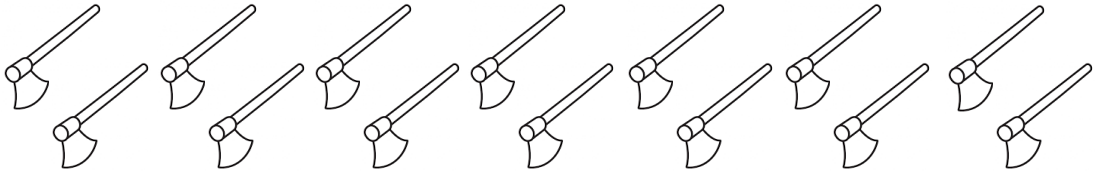

14

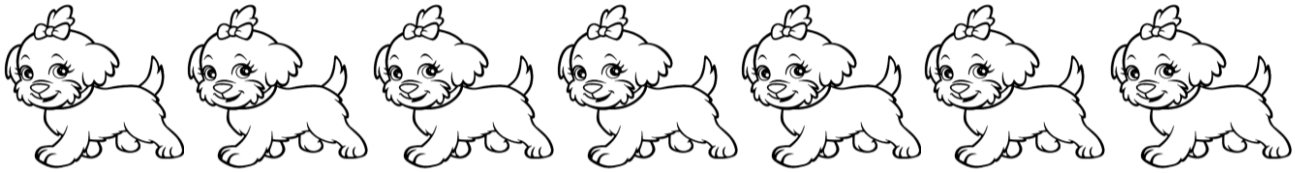

7

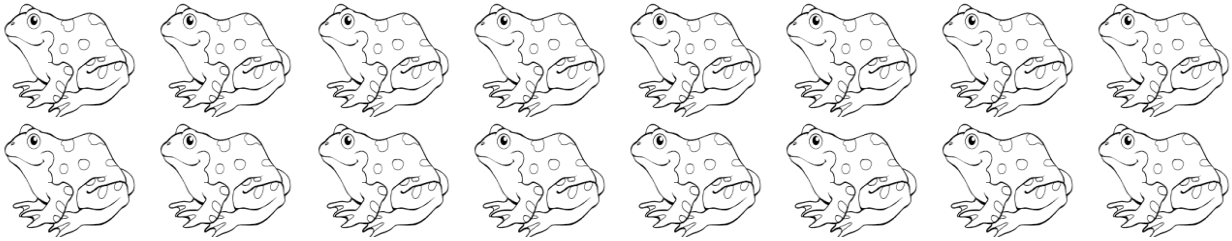

16

Q.1 Count and Write.

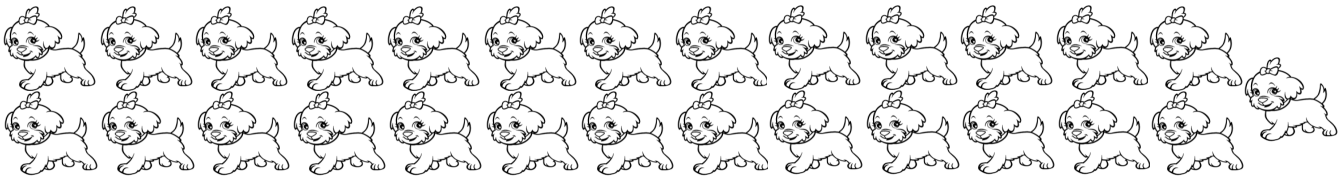

27

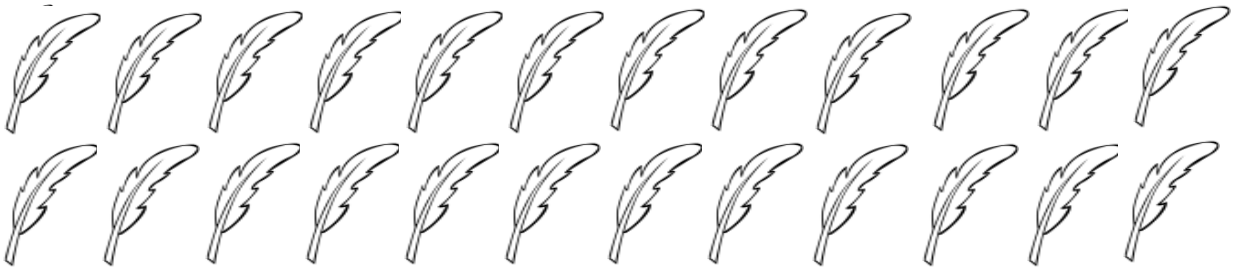

24

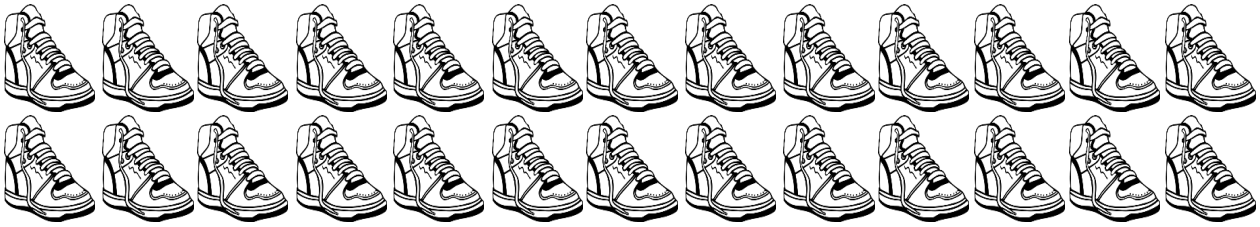

26

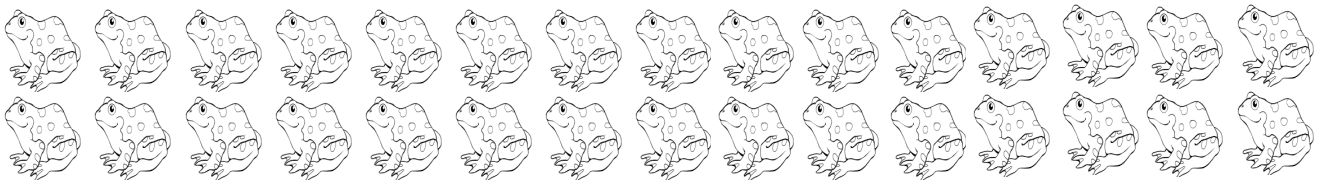

30

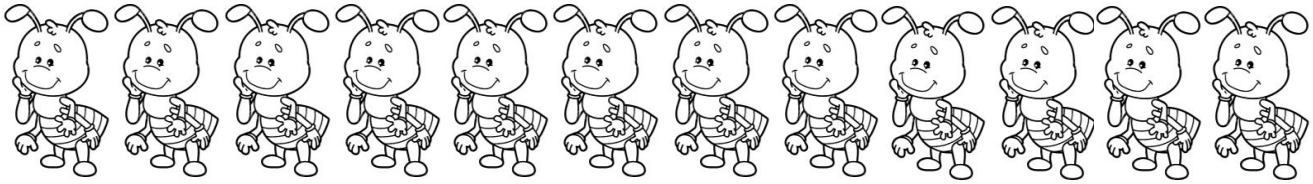

12

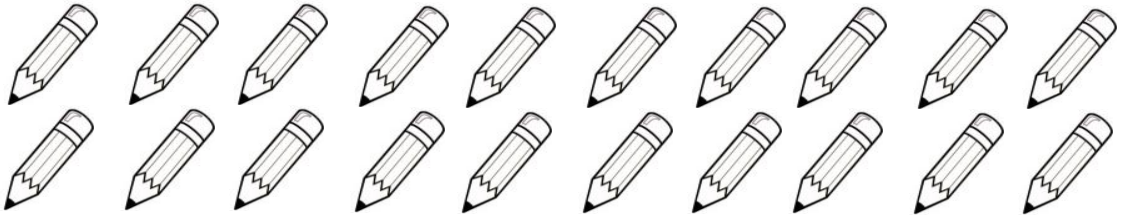

20

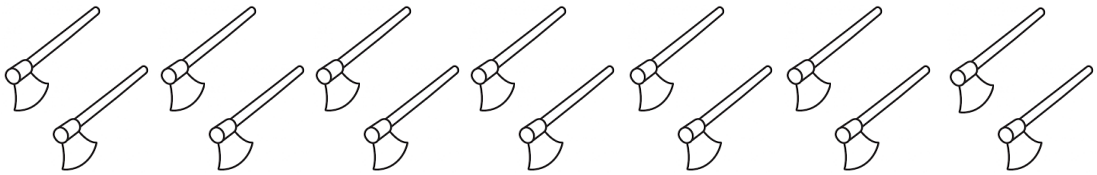

14

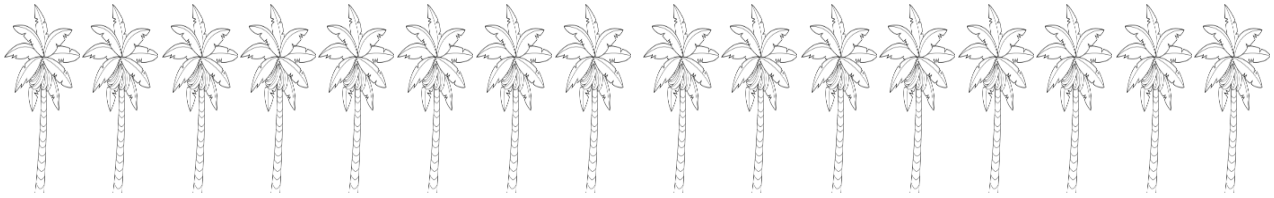

16

Q 1

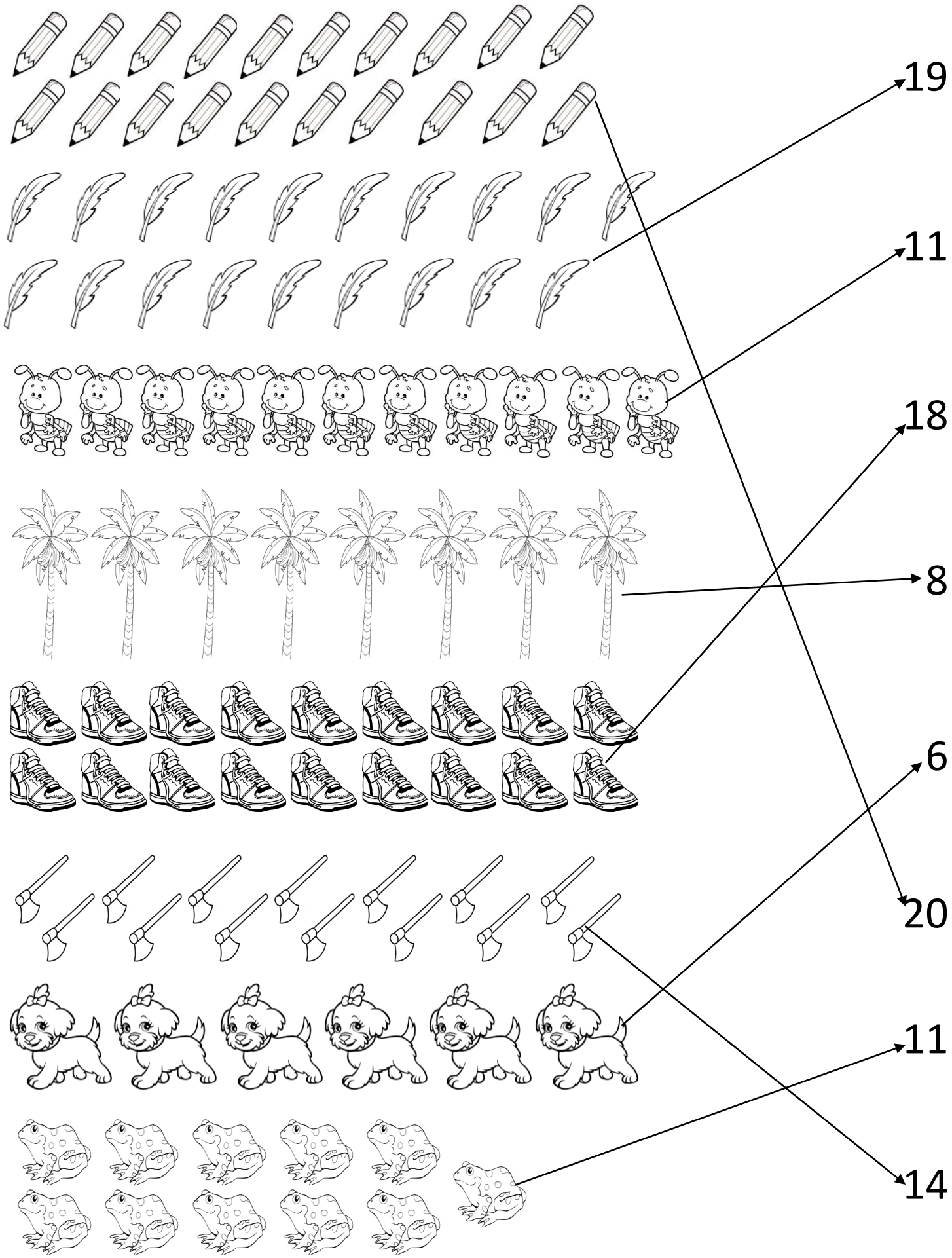

Count and Match.

Q.1

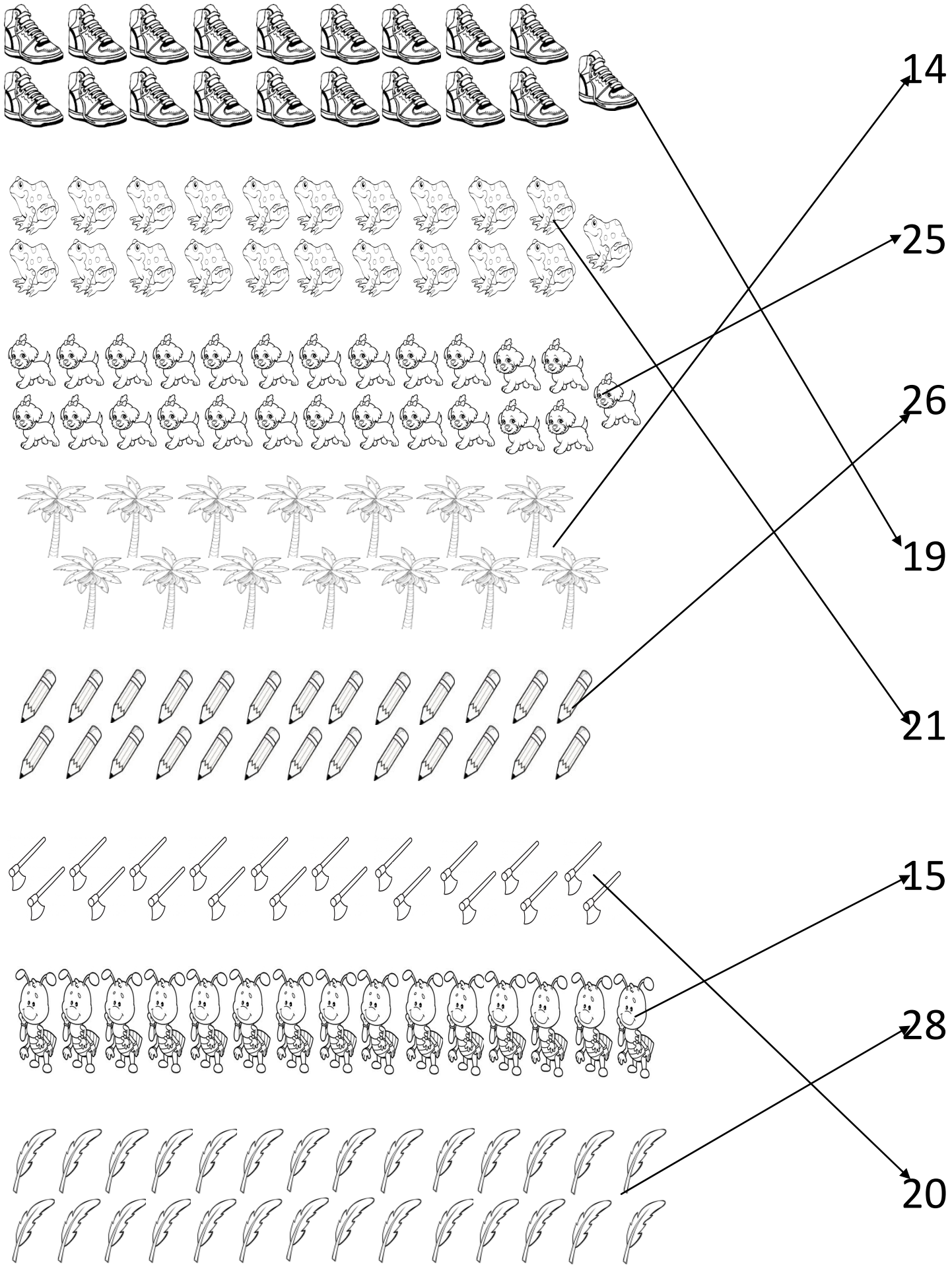

Count and Match.